KEEN ON EDUCATION
EARLY LEARNING RESOURCES

Longer / Shorter

Grade 1 Measurement Worksheet

Based on the pictures below, circle the correct answer.

Which is shorter?

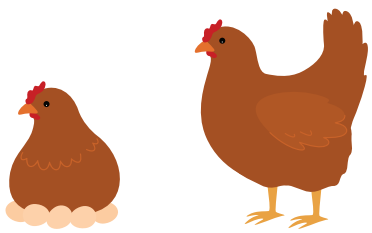

Which is longer?

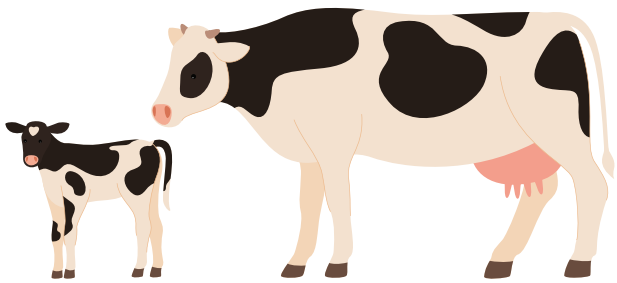

Which is taller?

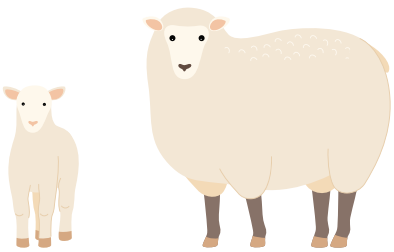

Which has longer legs?

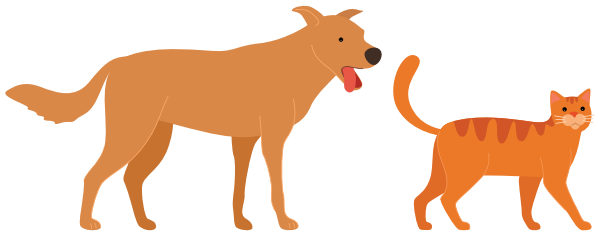

Which has a longer tail?

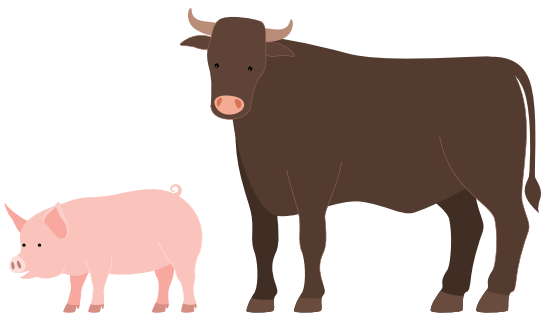

Which has a shorter neck?

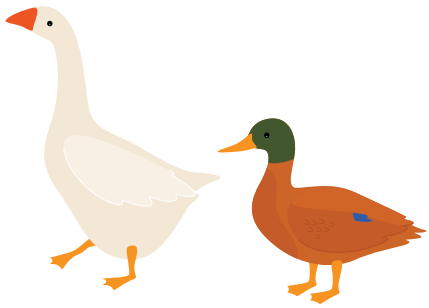